Kids Reading 4

Lesson 1

LITTLE FRUIT SHOPPER

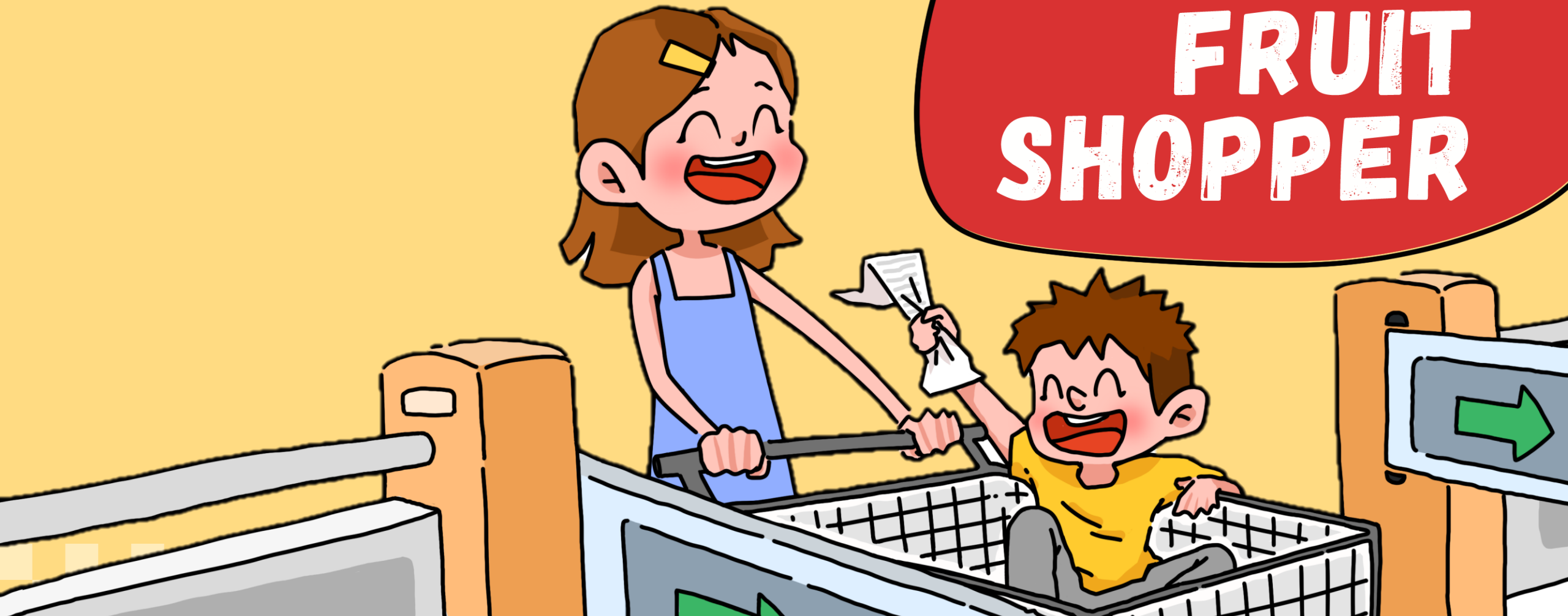

Say, Calculate, and Write

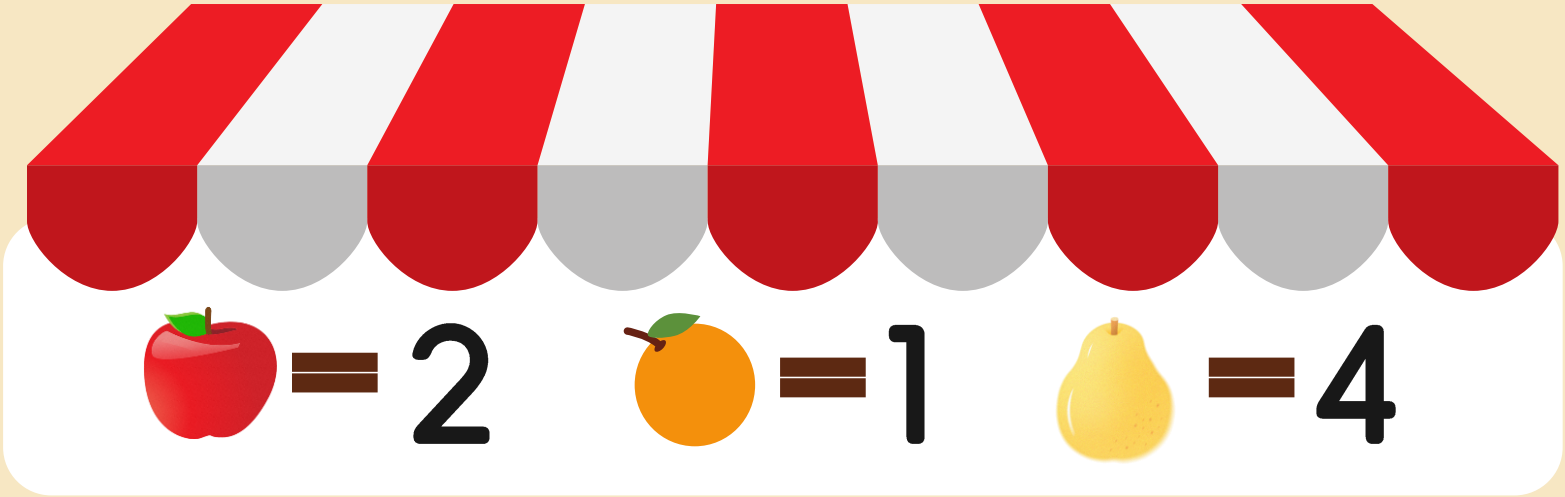

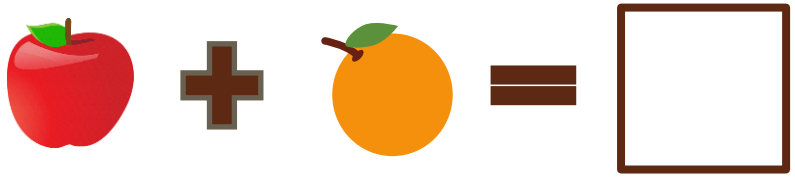

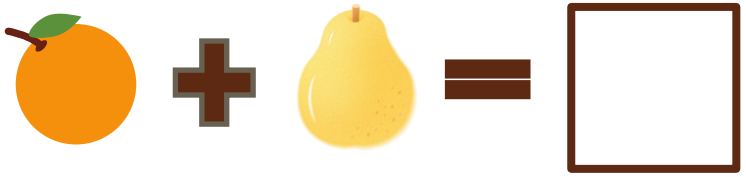

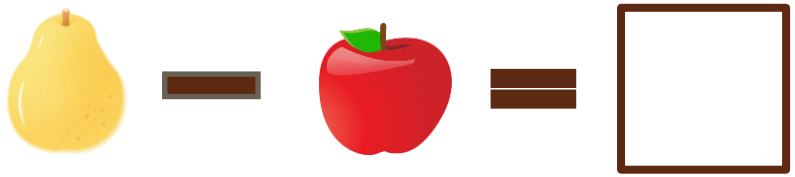

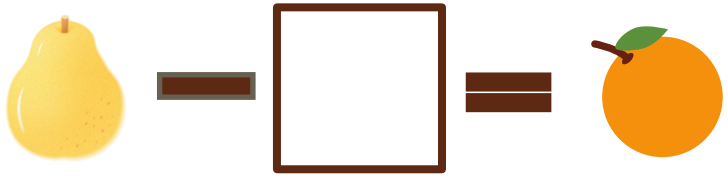

Molly and Bobby have a special shopping task!

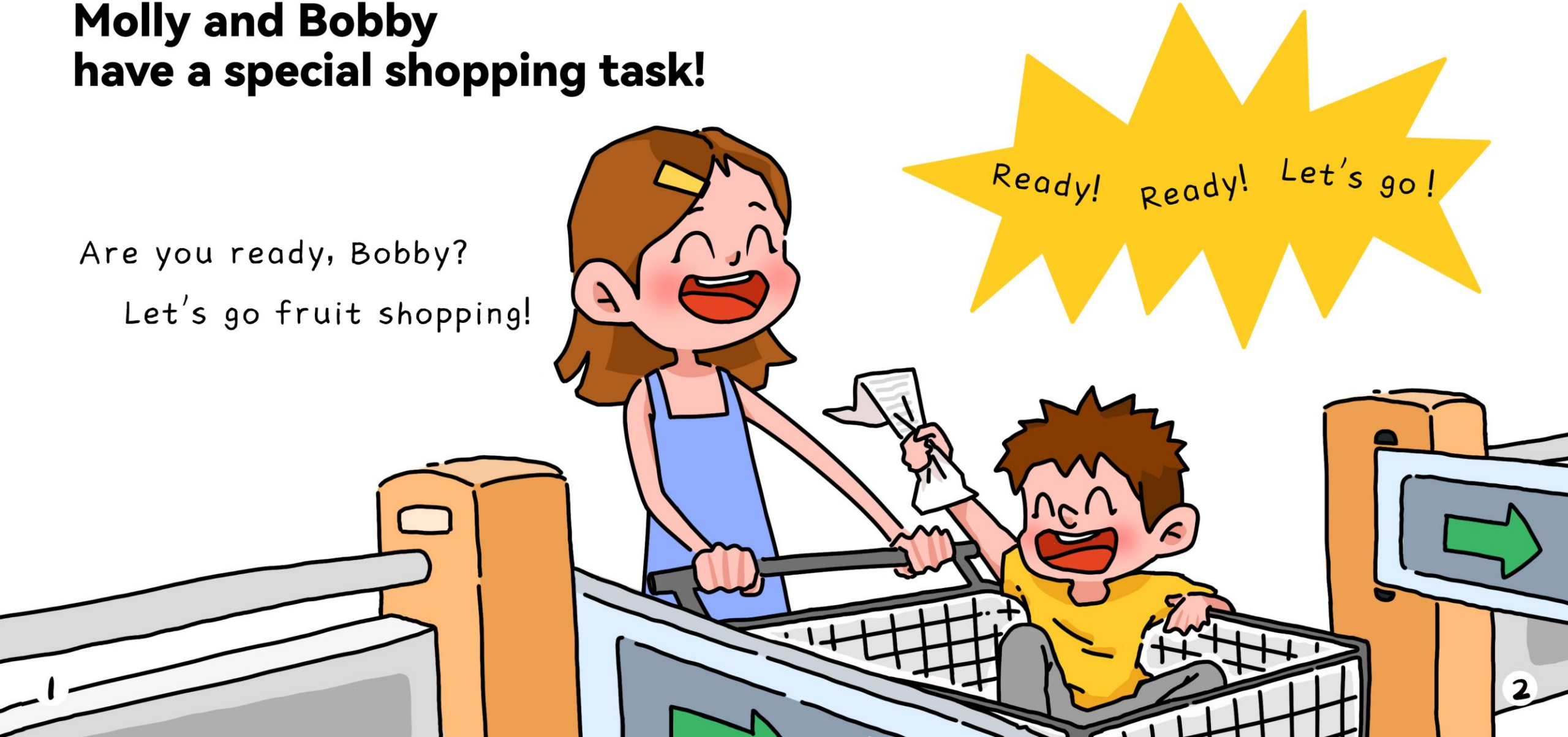

They go to the mango stall.

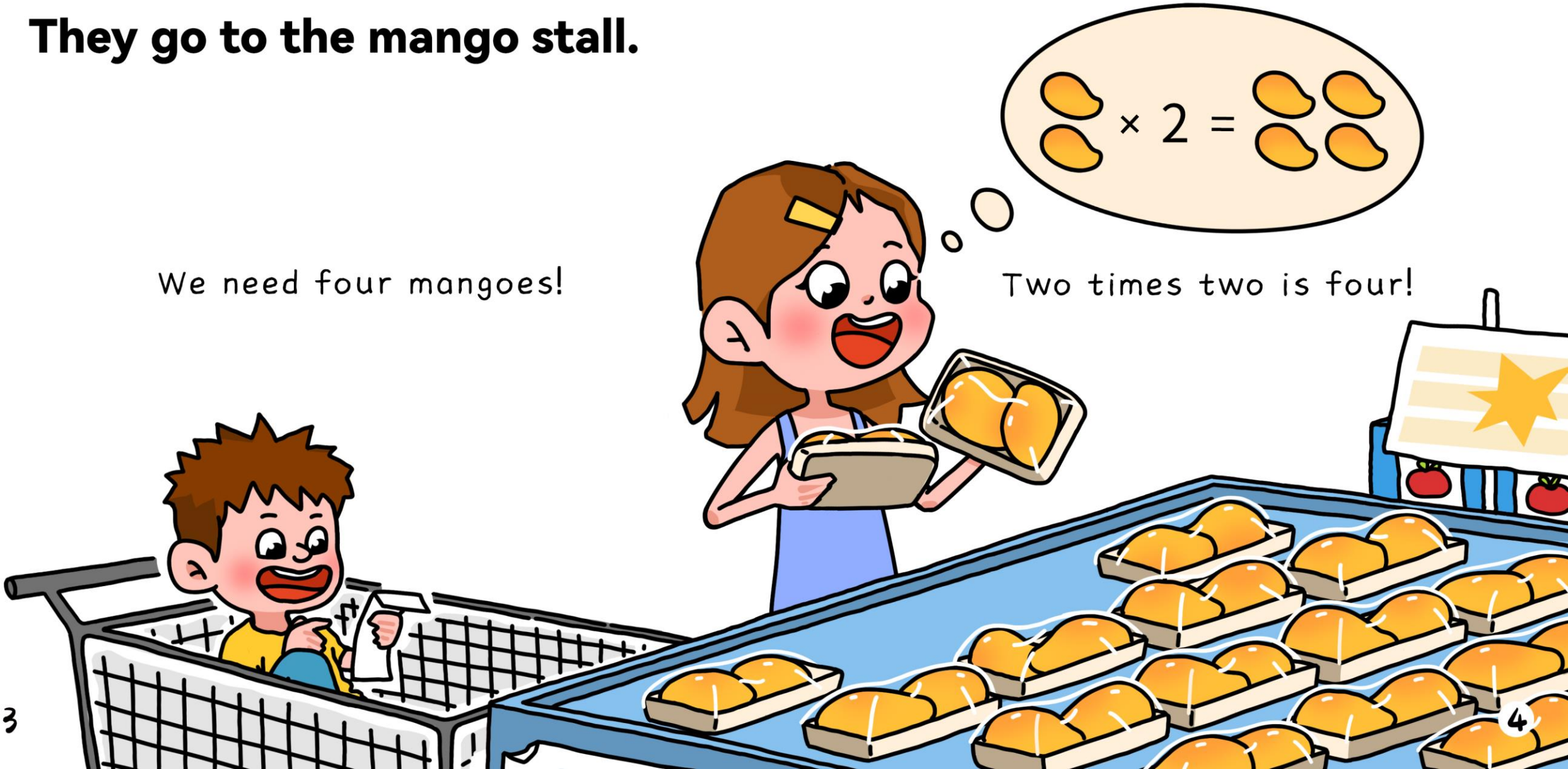

They arrive at the tomato stall.

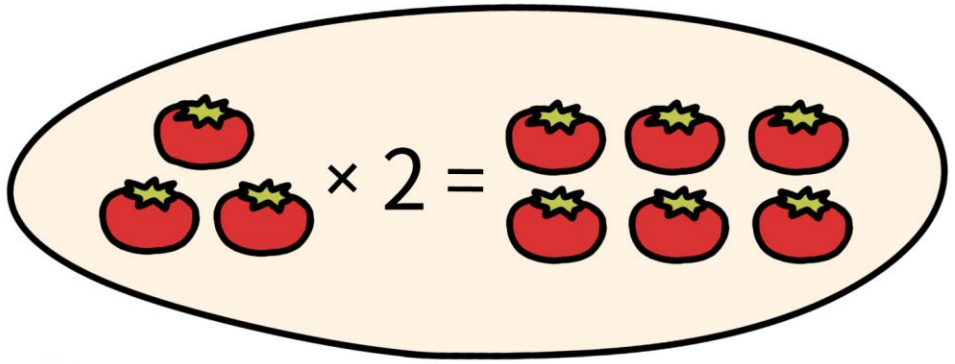

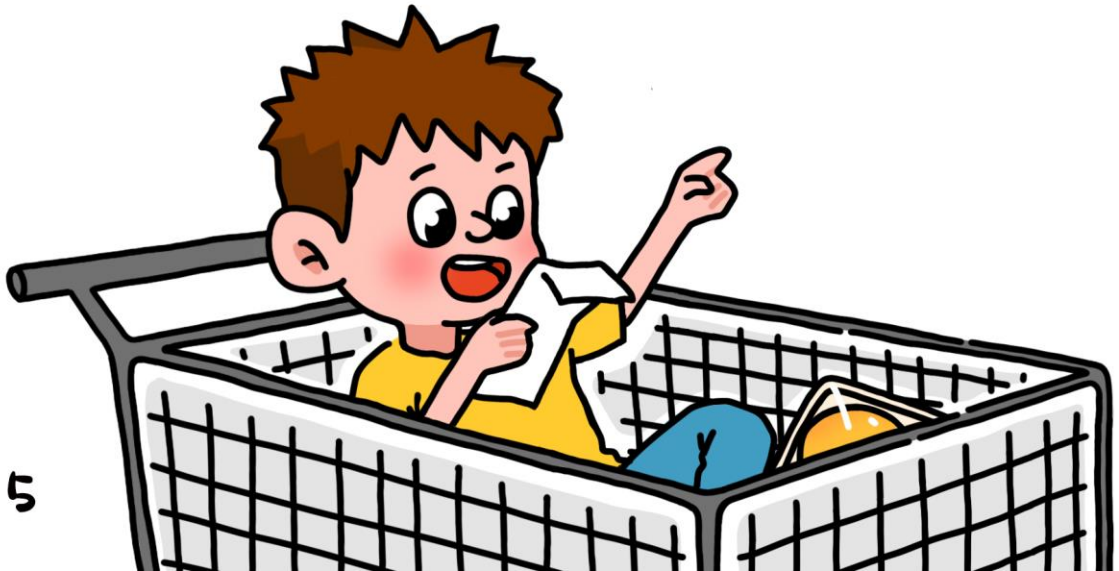

We need six tomatoes!

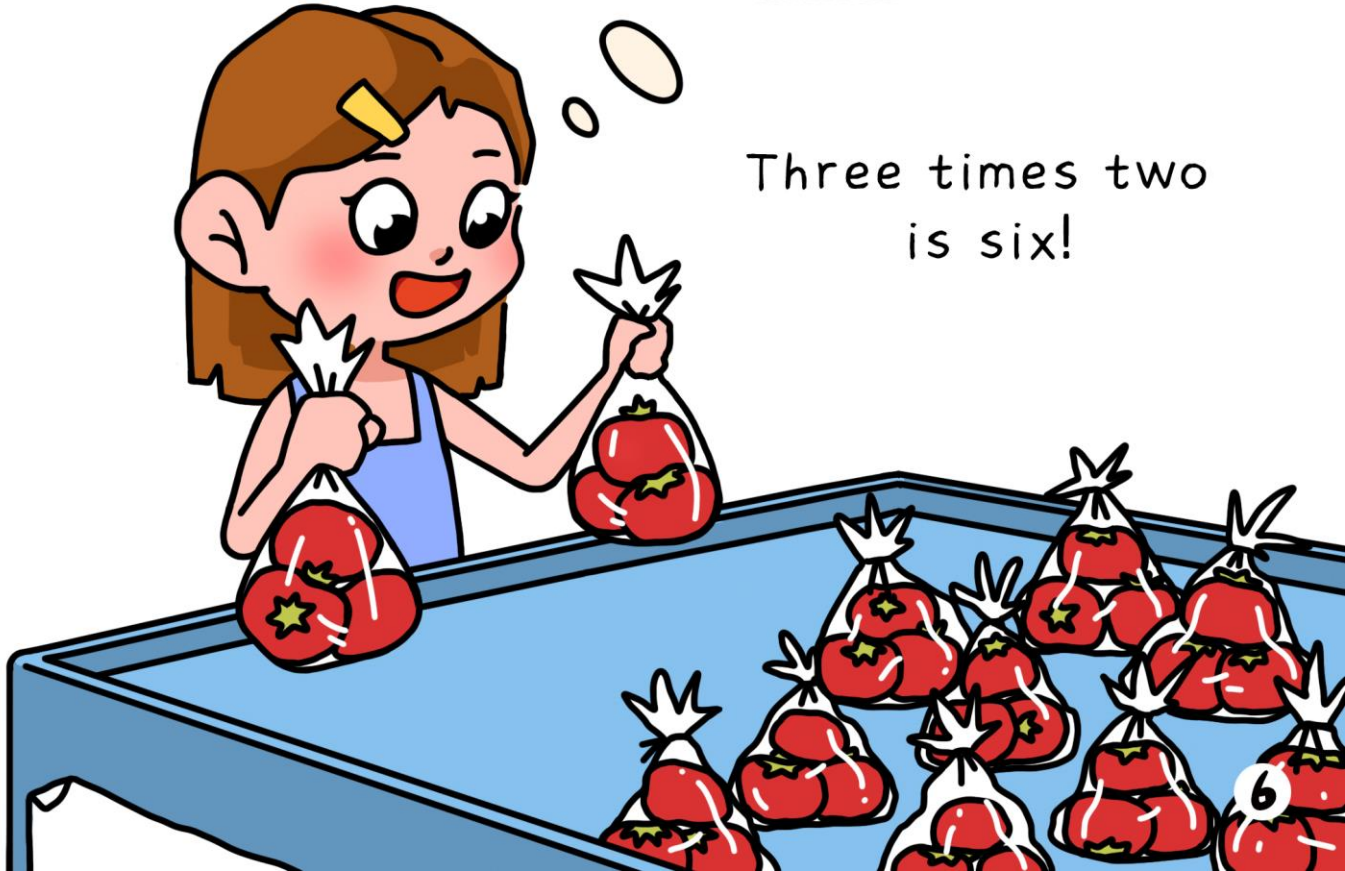

Three times two is six!

Then they find the peaches!

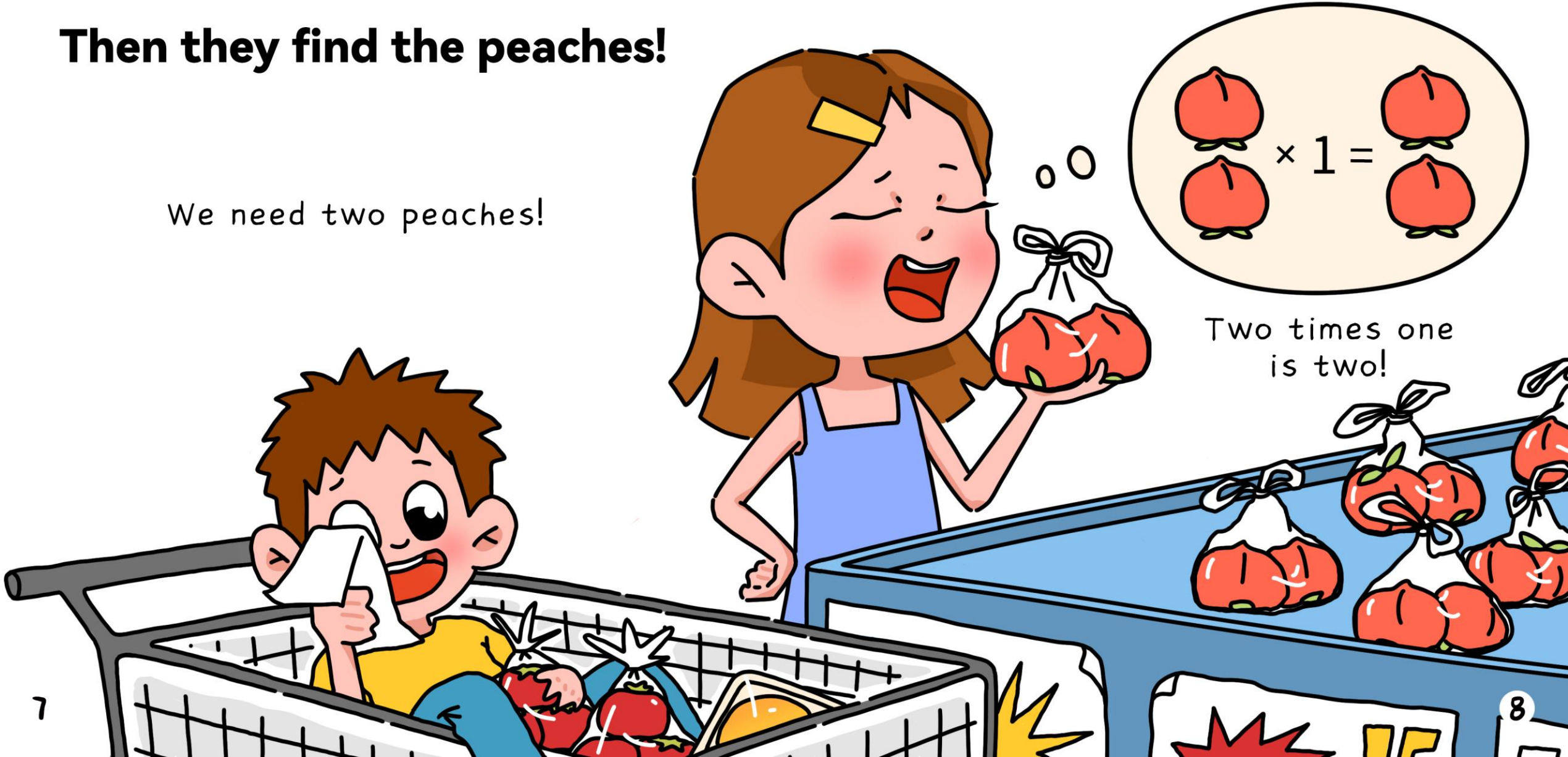

Next, they go to the apple stall.

We need eight apples!

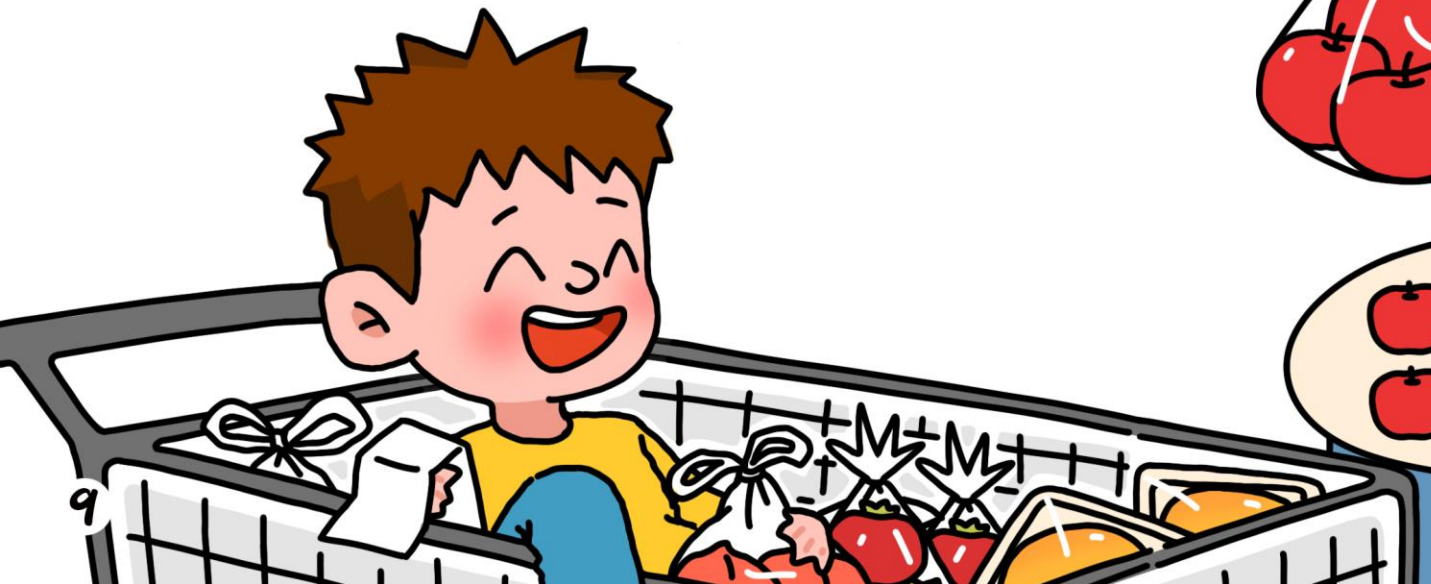

Four times two is eight!

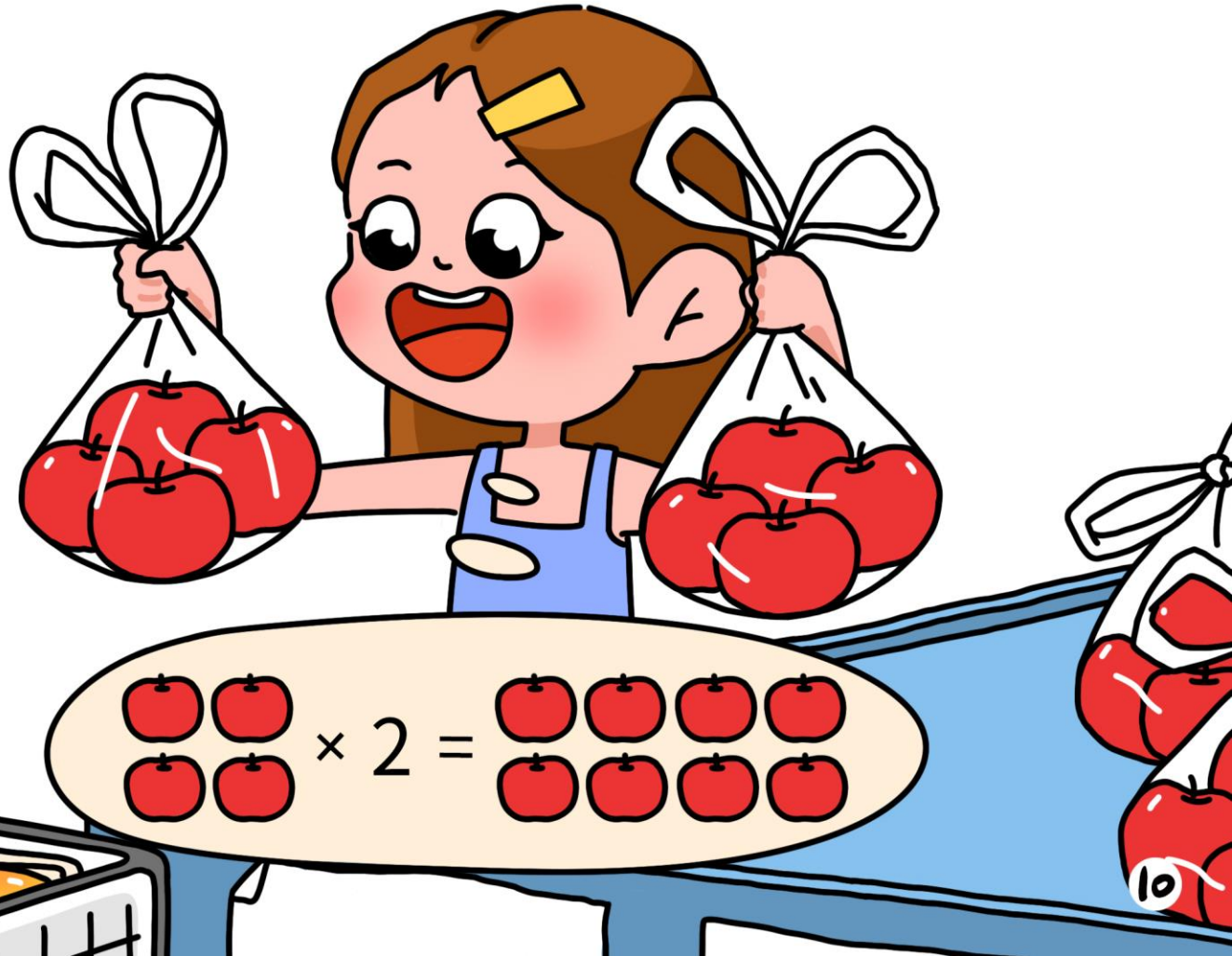

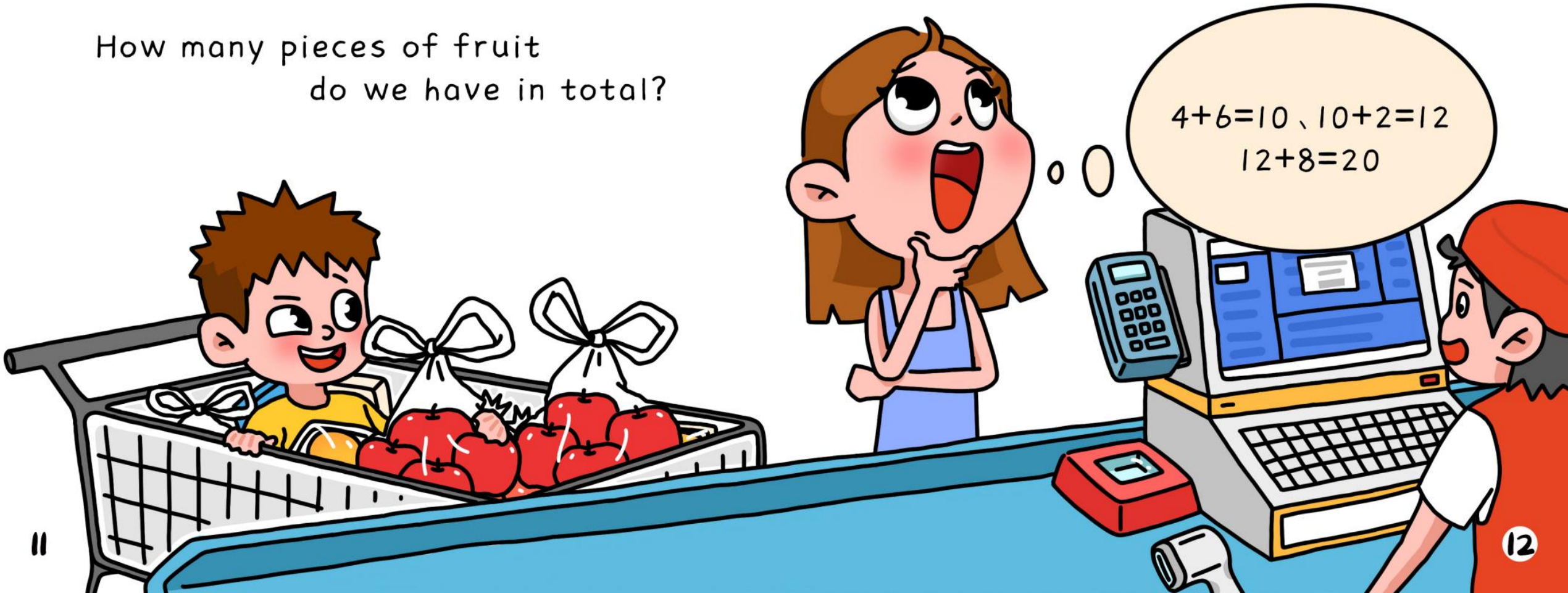

Finally, they are at the checkout counter.

How many pieces of fruit do we have in total?

Four plus six is ten.
Ten plus two is twelve.
Twelve plus eight is twenty!

Molly is too busy to notice Bobby.

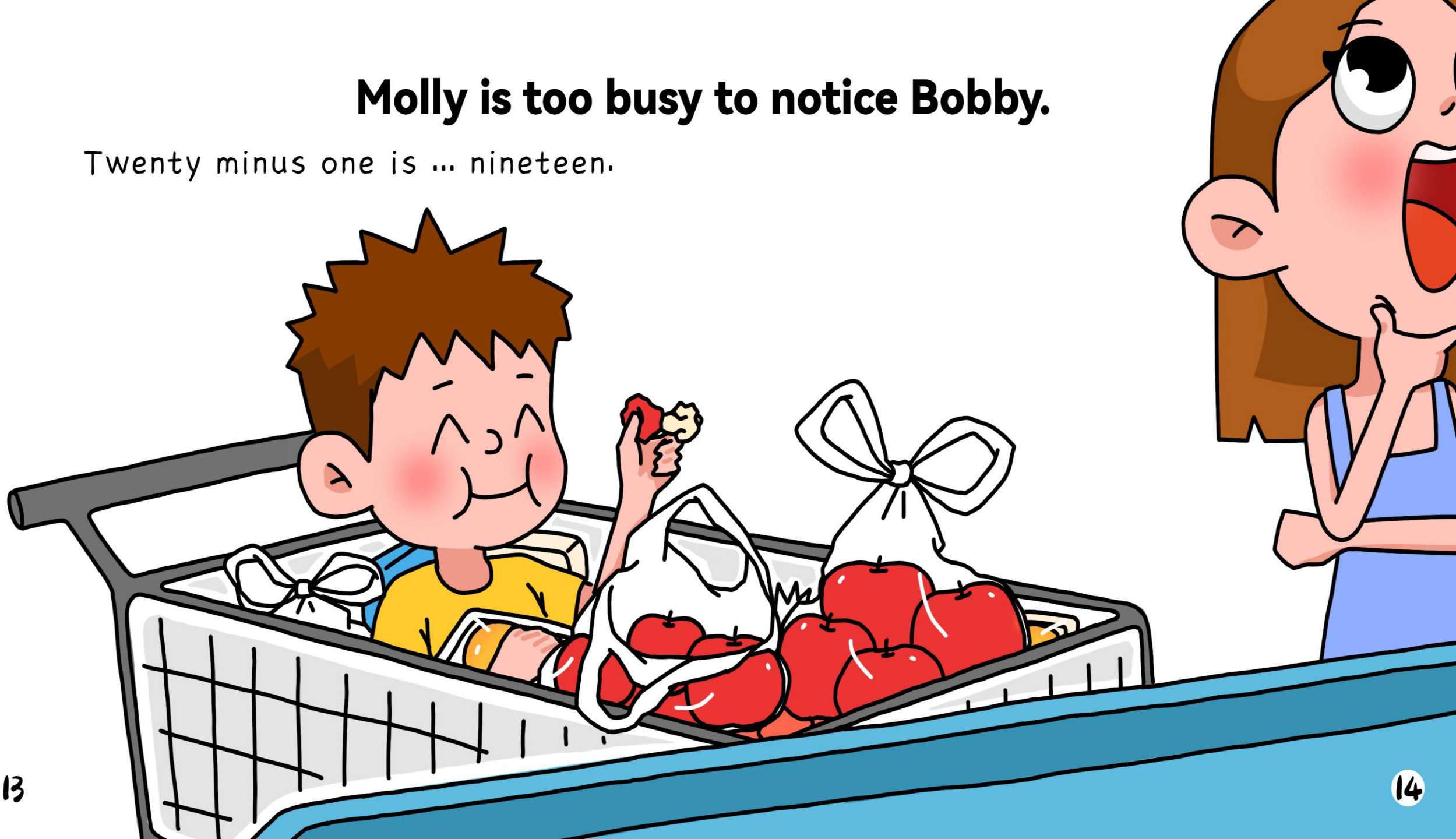

Twenty minus one is ... nineteen.

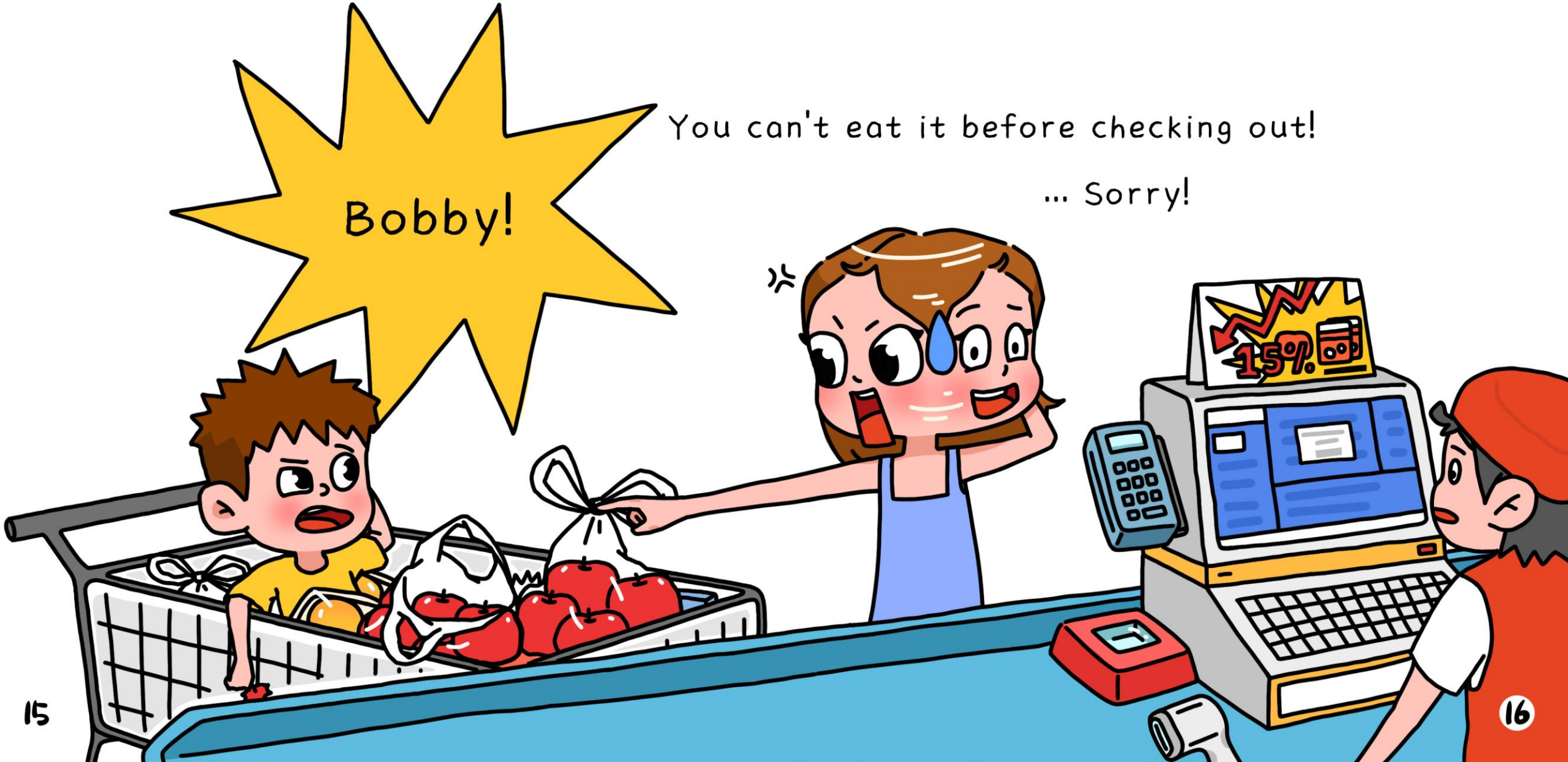
Bobby!
You can't eat it before checking out!
... Sorry!
15%

Nouns

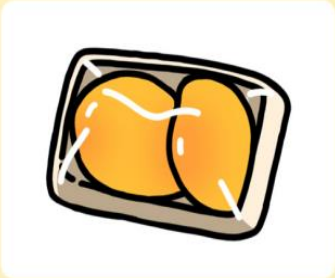

mangoes

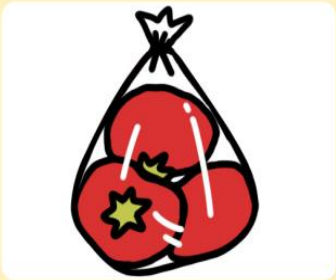

tomatoes

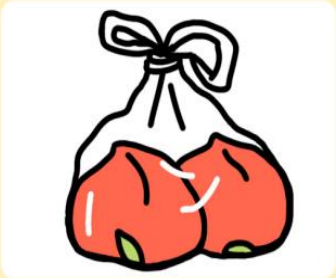

peaches

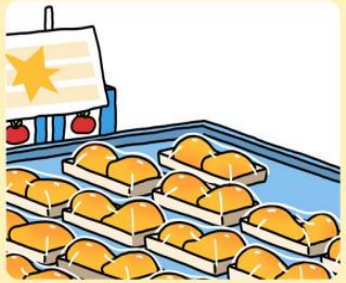

stall

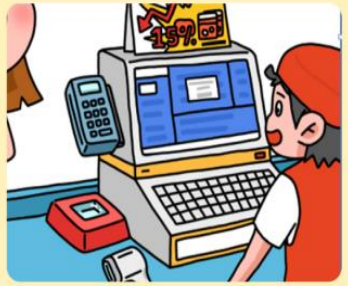

checkout counter

Math

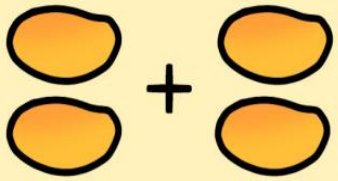

plus

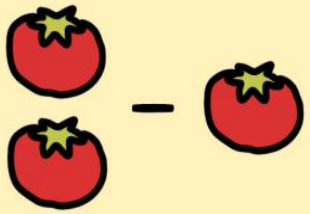

minus

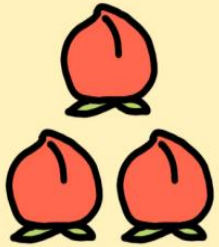

× 2 =

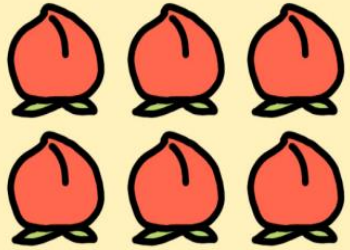

times

in total

Say and Write

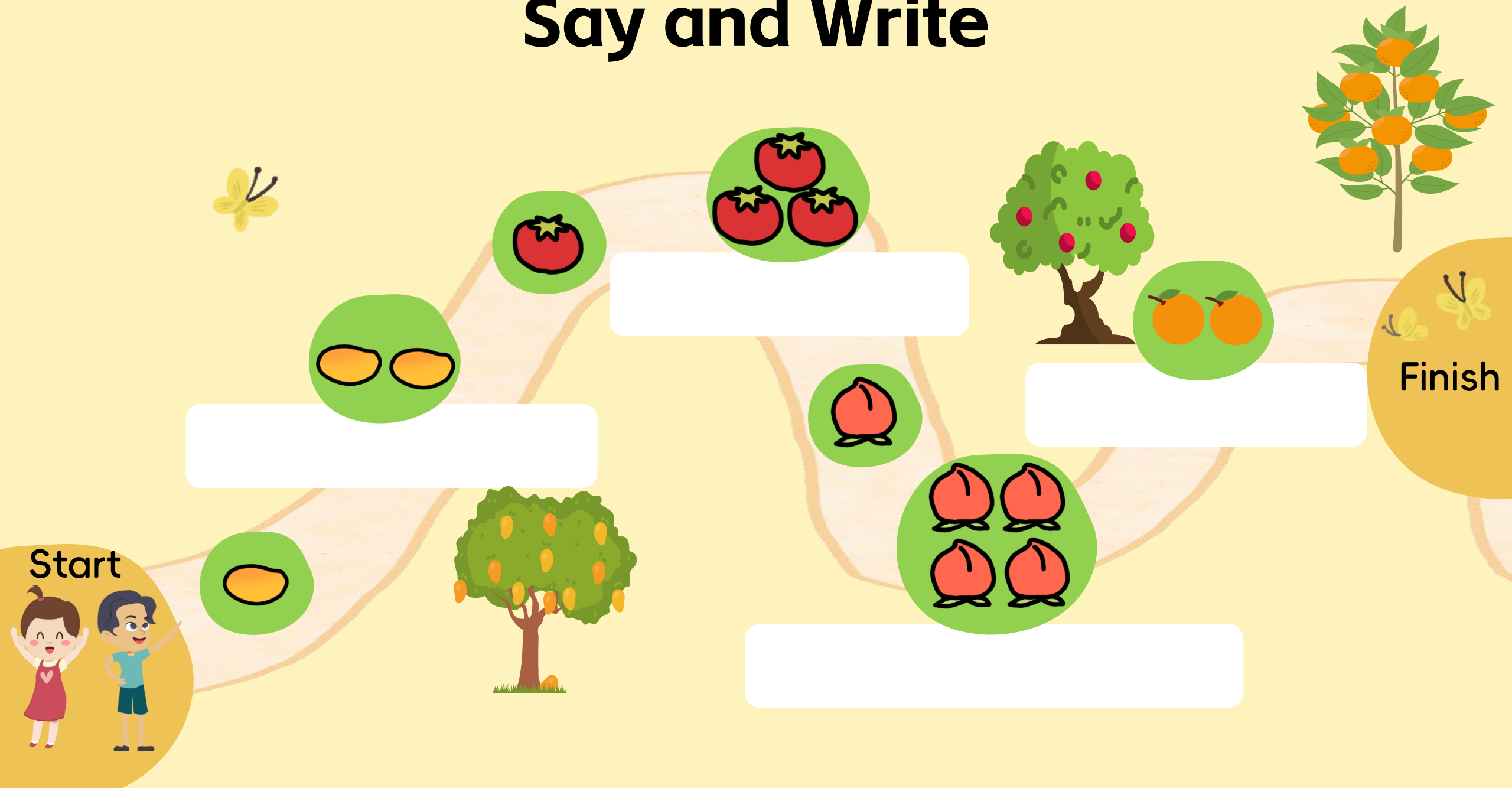

Say and Match

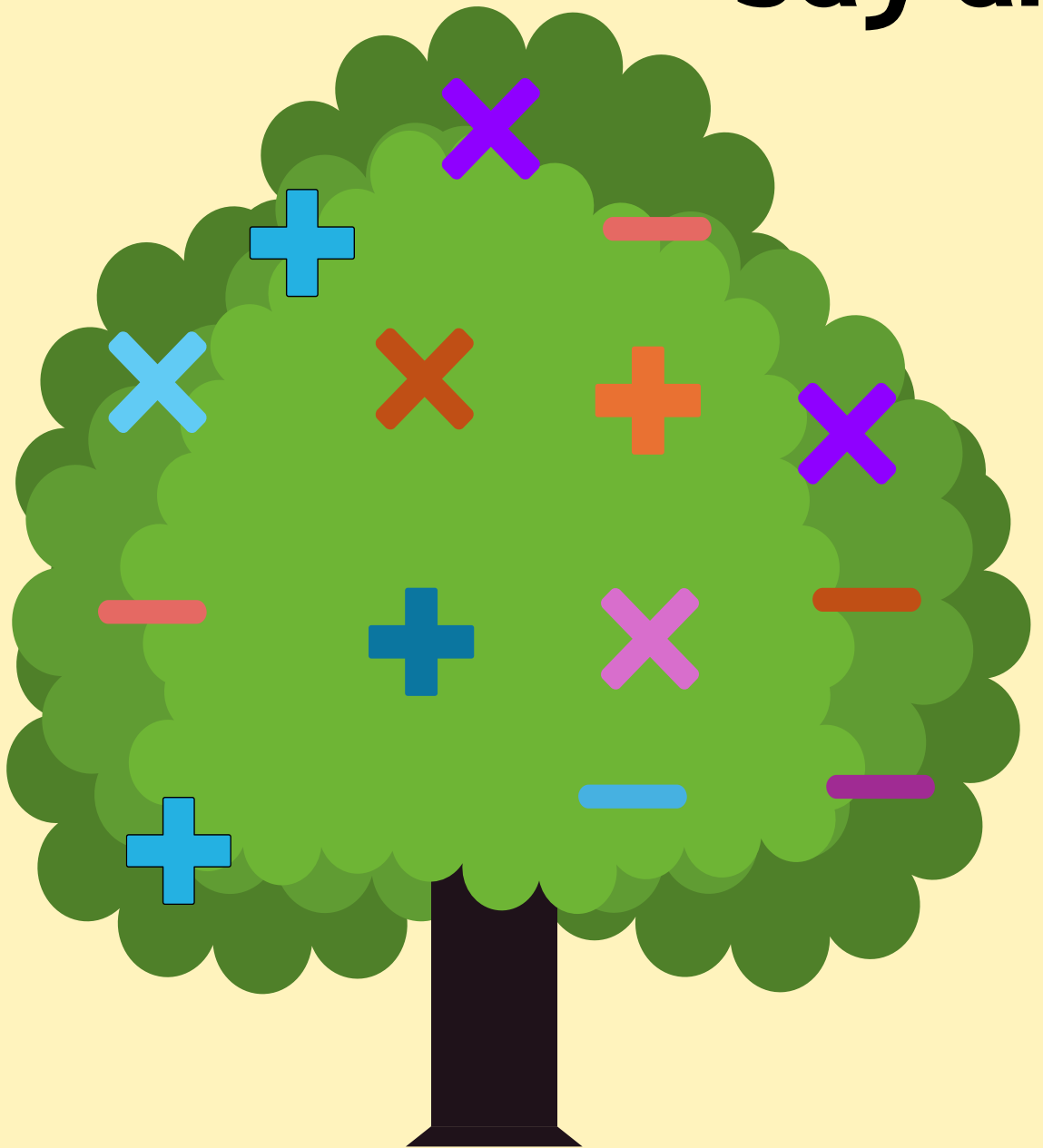

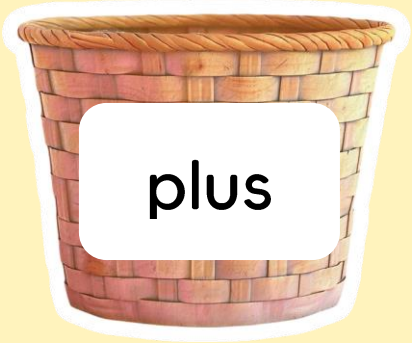

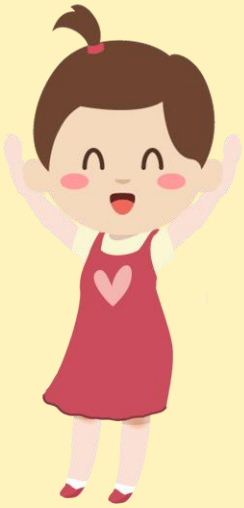

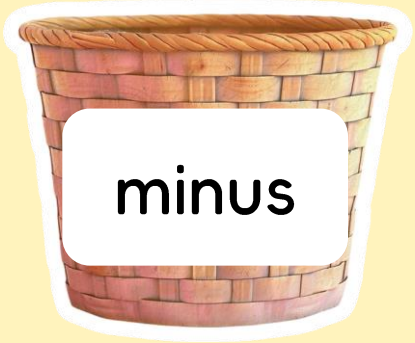

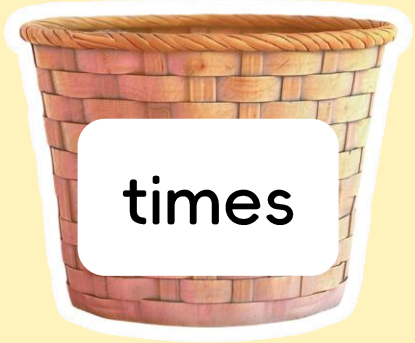

Calculate and Complete

✚ plus	▬ minus	✖ times

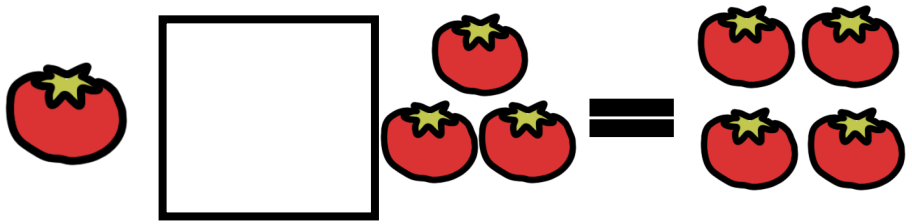

One ____ three is four.

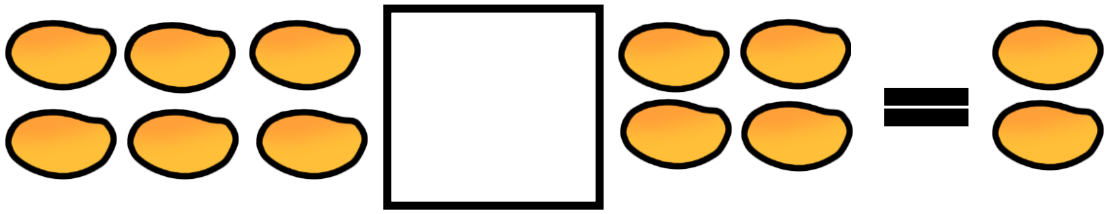

Six _____ four is two.

Calculate and Complete

✚ plus	▬ minus	✖ times

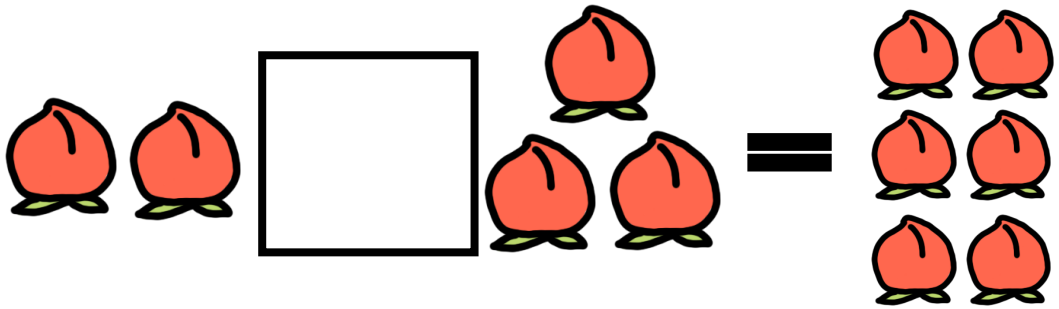

Two ____ three is six.

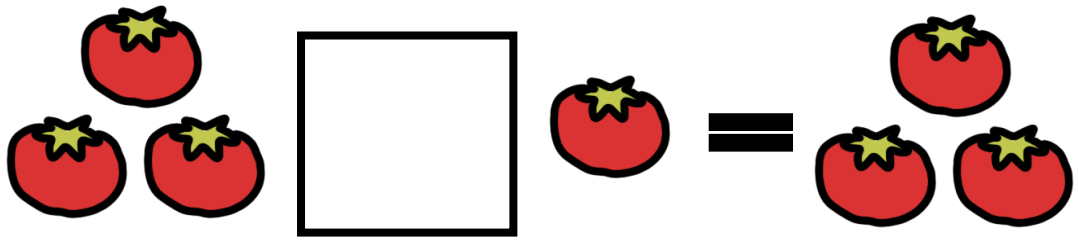

Three ____ one is three.

Calculate and Complete

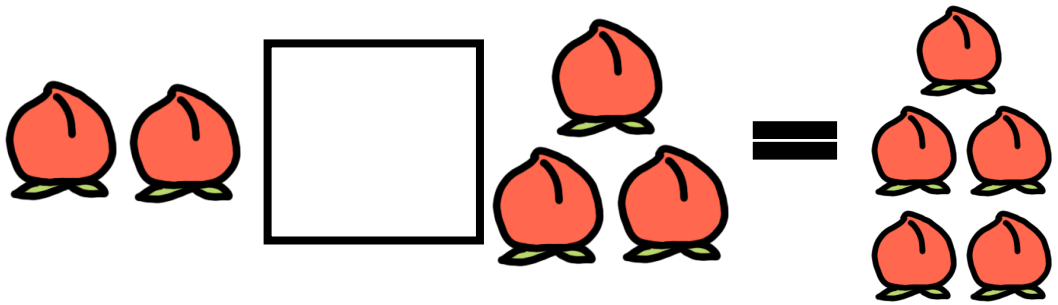

Two _____ three is ____.

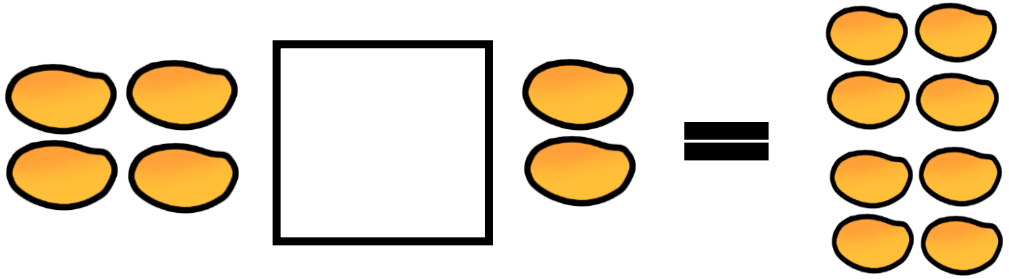

Four _____ two is _____.

Solve, Write, and Say

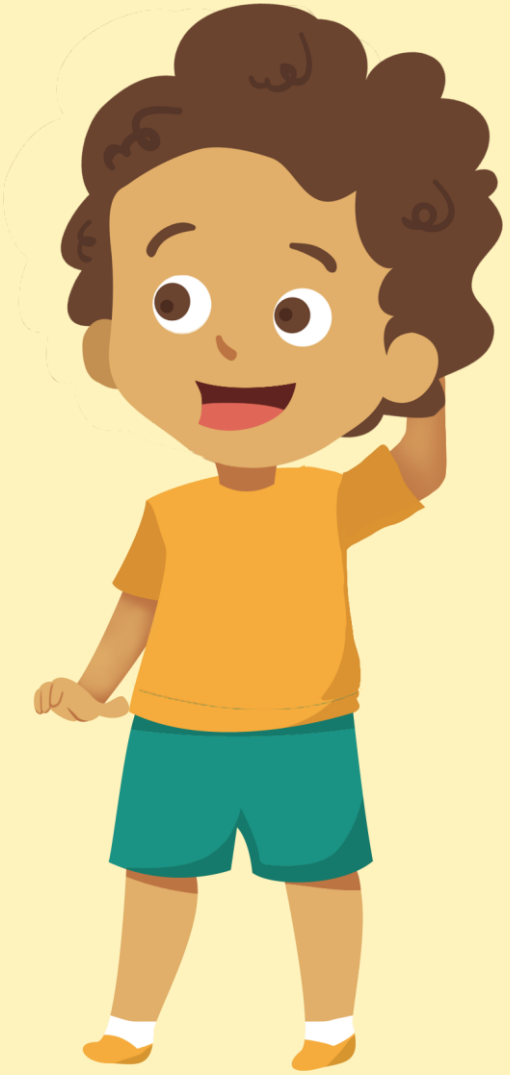

$5 + 8 = \square$

$12 - \square = 7$

Solve, Write, and Say

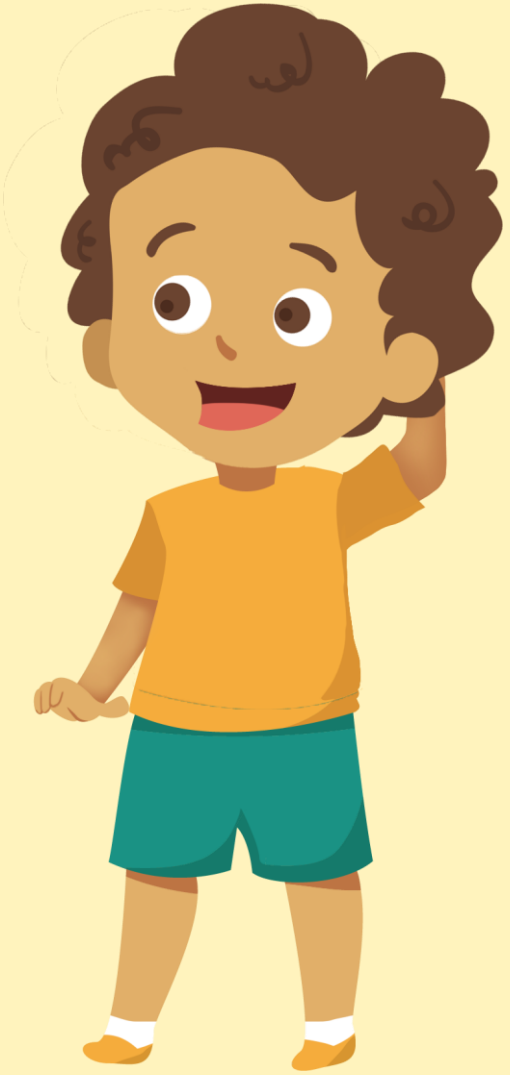

$3 \times 4 = \square$

$\square \times 5 = 25$

Role-Play the Dialogues

We need five apples.

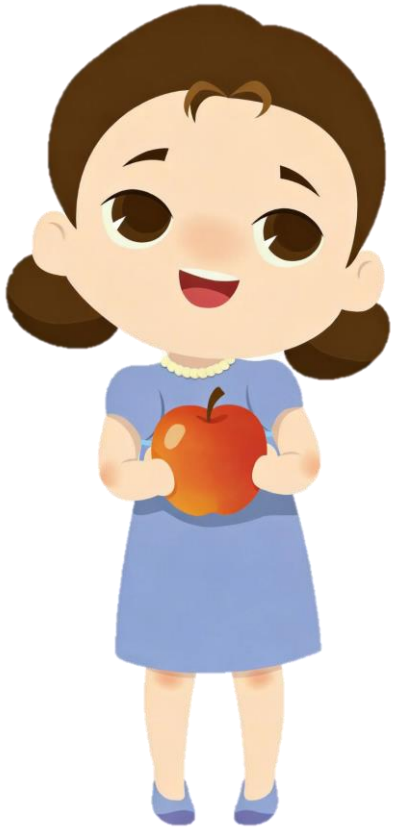

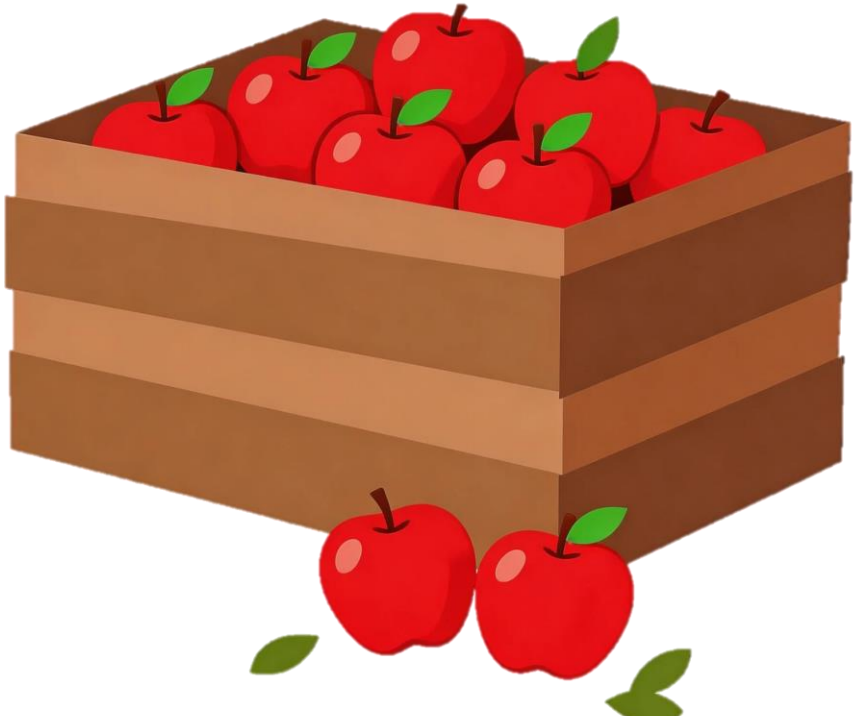

Three plus _____ is five.

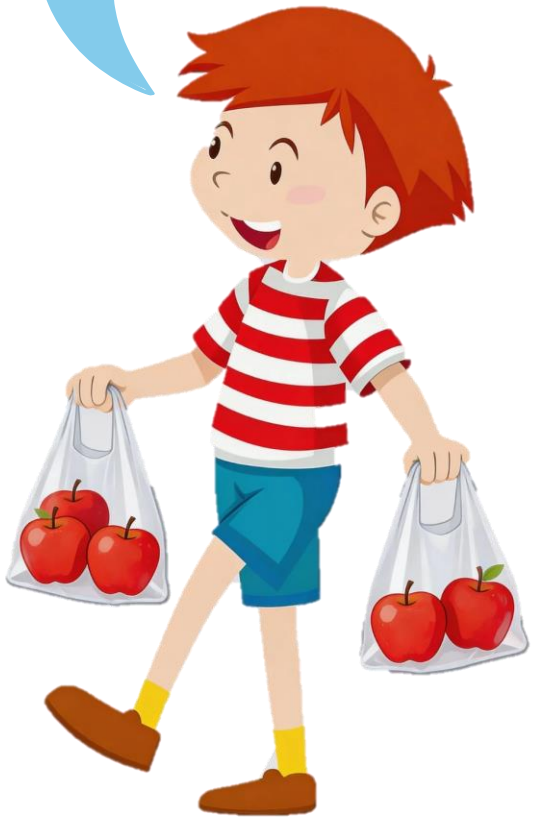

Role-Play the Dialogues

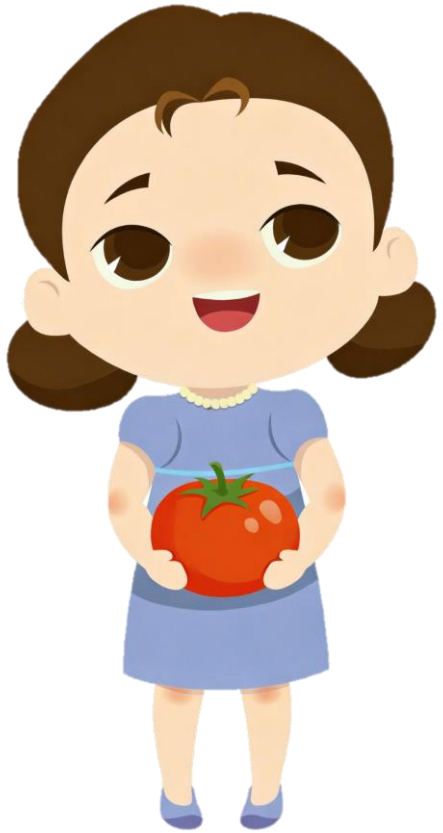

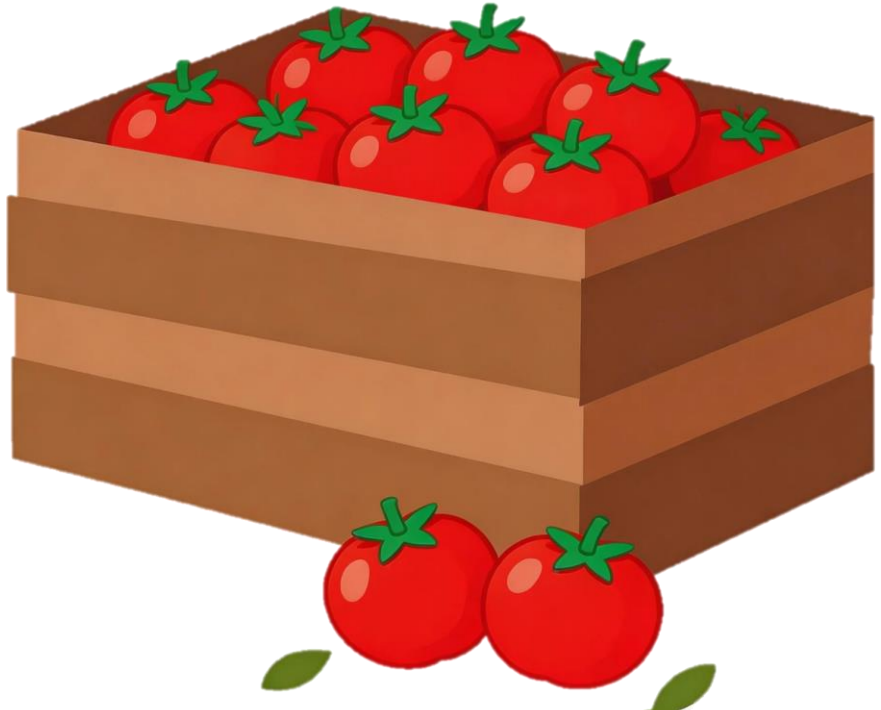

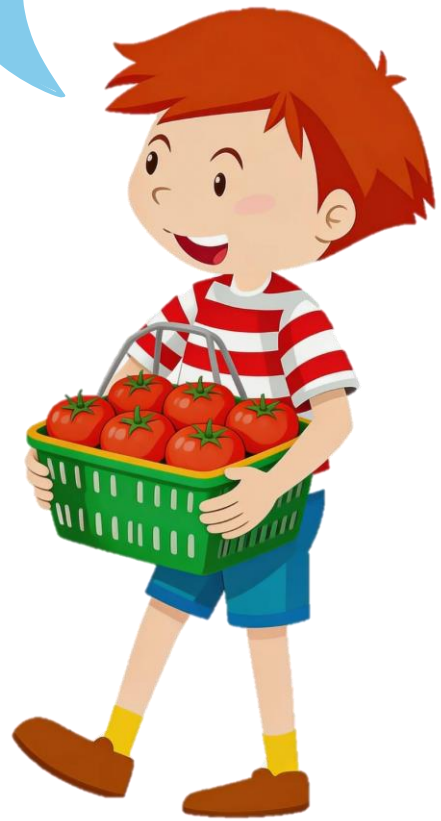

We need six tomatoes.

Nine _____ three is six.

Role-Play the Dialogues

We need six mangoes.

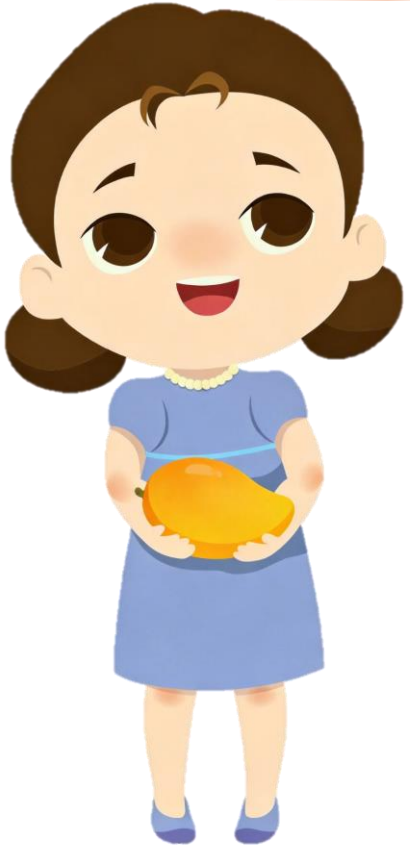

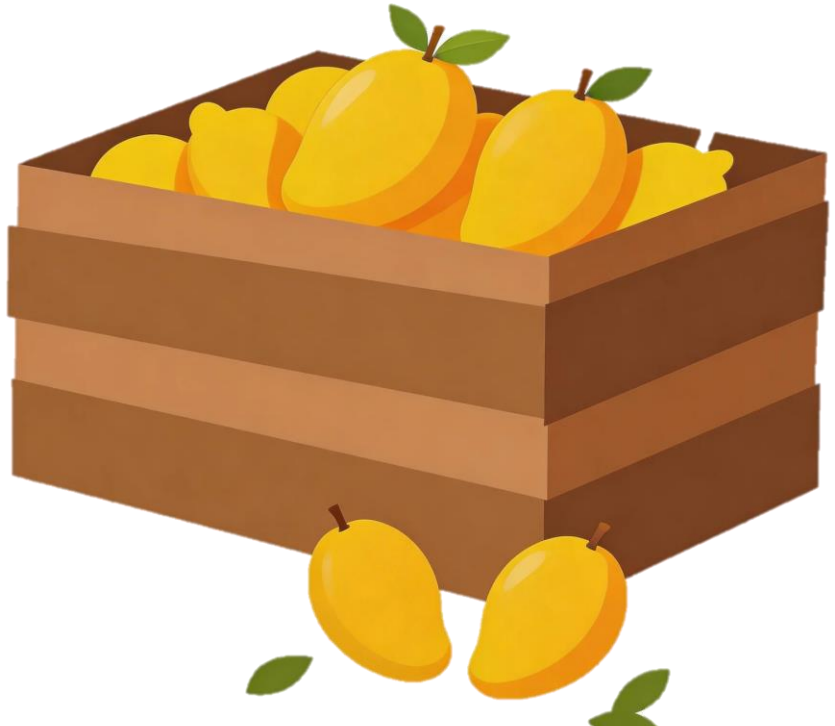

Three times _____ is six.

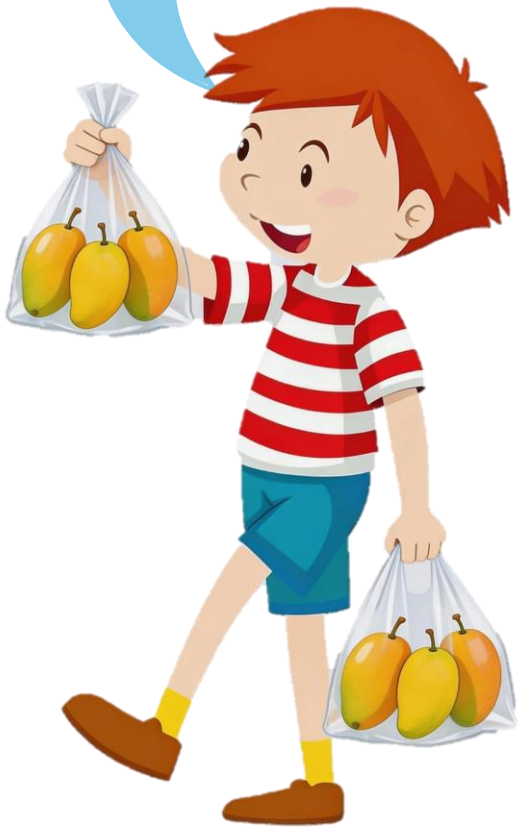

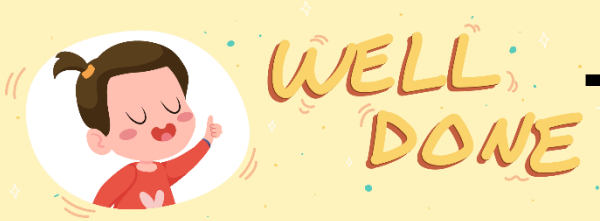

Today, we learned some words and sentences.

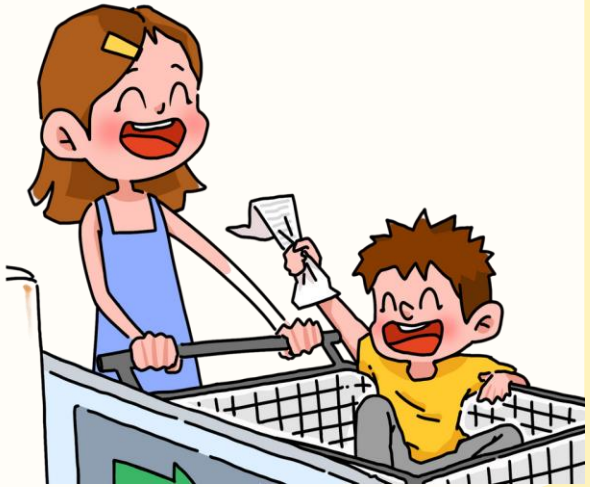

Words:

stall mangoes tomatoes peaches in total

times plus minus checkout counter

Sentences:

Two times two is four.

Four plus six is ten.